Geology Summer Independent Learning: Introduction to Evolution and Mass Extinction Events

First Life Episode 1 – "Arrival" (David Attenborough)

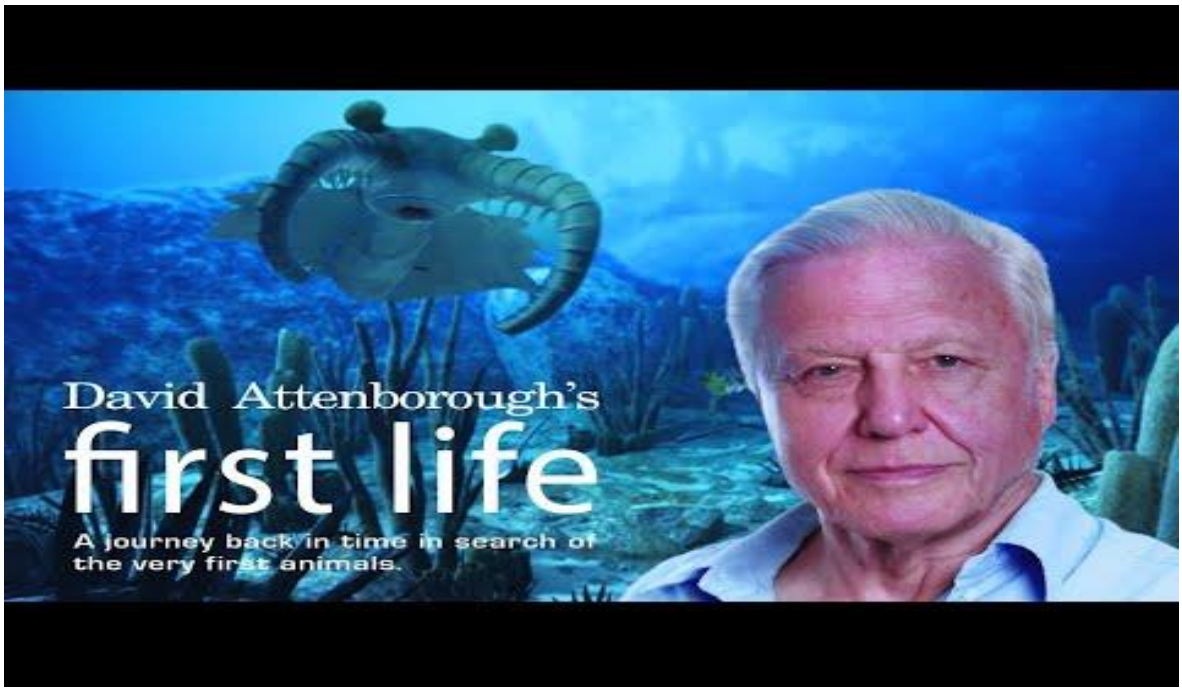

- Watch the video in the link https://www.youtube.com/watch?v=bpAMofkm6ho and answer the questions below.

1) According to the video, how old are Stromatolites? Which process do they use to obtain energy? How do they provide evidence for early life?
2) In Attenborough's video, what environment is claimed to have created the first cell? Outside of the video, there many other environments that are claimed to have created the first cell, what environments are these?
3) David Attenborough stated Charnia was clearly alive; how do we know that they were a living organism? What type of organism were they?
4) For what timeframe were microscopic single-celled organisms the only organisms on Earth?
5) What is "Snowball Earth" and how is it significant in the evolution of life? Which organisms thrived and still exist today?
6) How did oxygen increase on Earth to facilitate the evolution of complex life?
7) What was the Cambrian Explosion?
8) Which organism does Attenborough describe as being one of the first multicellular organisms? Why was it advantageous for the cells to work together as a colony rather than as single celled organisms?

First Life Episode 2 – "Conquest" (David Attenborough)

1) What is the significance of collagen in sponges? What happens when you break down a sponge into its constituent cells?
2) How were the fossils of Mistaken Point dated?
3) How did the Ediacharan fauna differ in body plan compared to modern organisms?
4) What was the significance of animals being able to move?
5) Why are the nose and the eyes near the mouth?
6) A lagerstätte is …. (refer back to your Fossils notes from December!). Where is described as one of the world's most important fossil bearing sites? Why is it so significant?
7) Describe the morphology (shape and features) and mode of life of:

a) Dickensonia
b) Kimberella
c) Hallucigenia
d) Anomylacaris
e) Opabinia
f) Wiwaxia

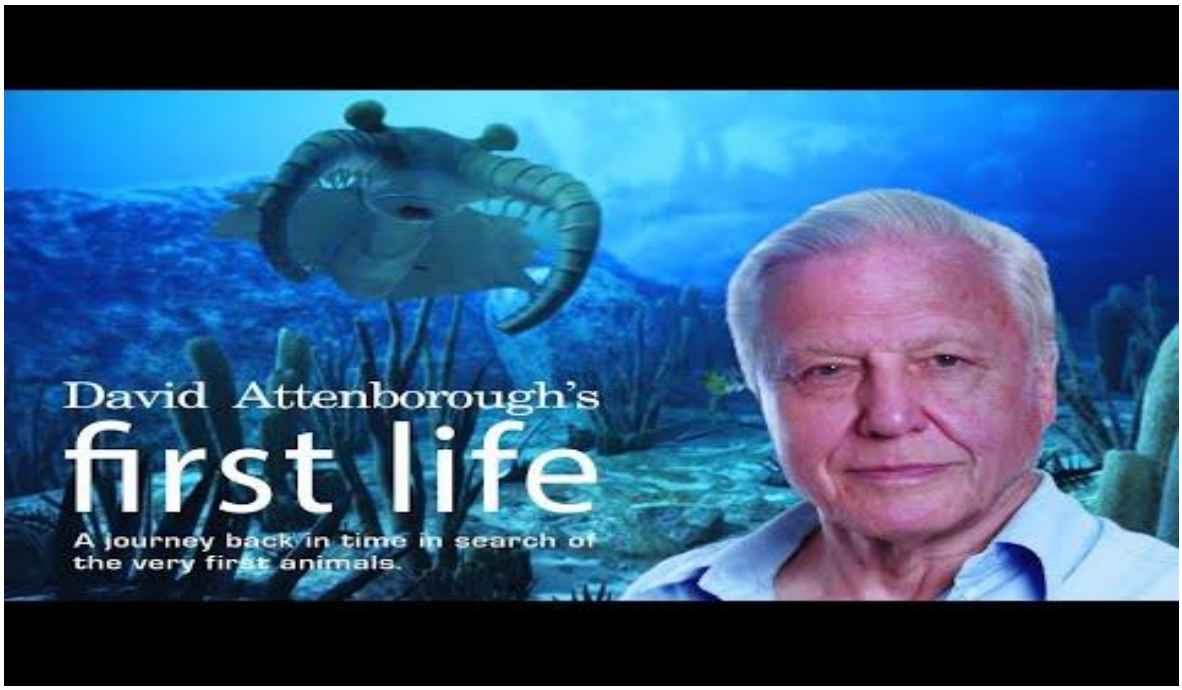

Watch the video in the link https://www.youtube.com/watch?v=eiDPerEOWFk

and use the video to describe how different trilobites were morphologically adapted to their environment and mode of life. see the Trilobites PowerPoint on Moodle to help you. You should identify whether your trilobite is:

- Benthic, Nektonic or Pelagic
- Predator or Prey (or both!)
- Key morphological features

- Adaptations for mode of life (e.g. Deiphon has an enlarged glabella; what might this suggest about how it lived? Hint: what is the function of the glabella?).

Describe, sketch and annotate:

Deiphon

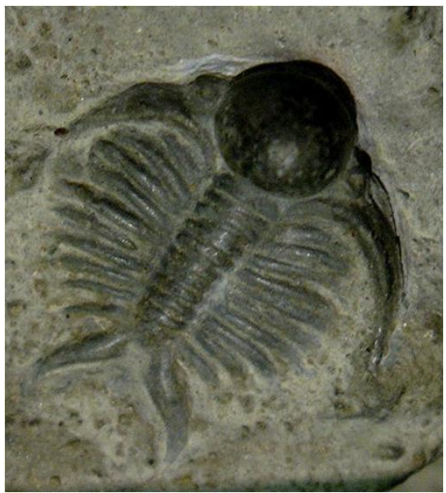

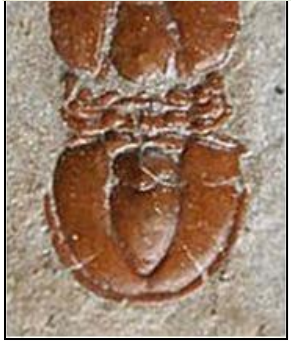

Paradoxides

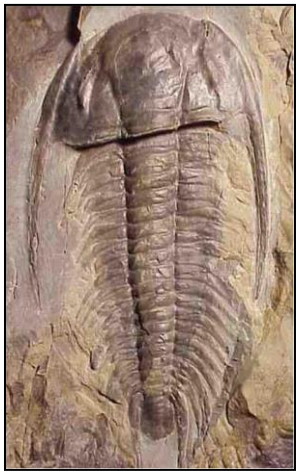

Neoasaphus

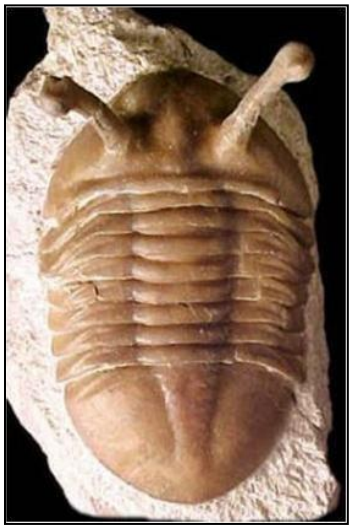

Erbenochile

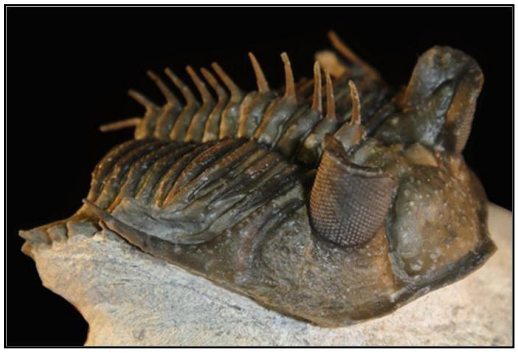

Walliserops

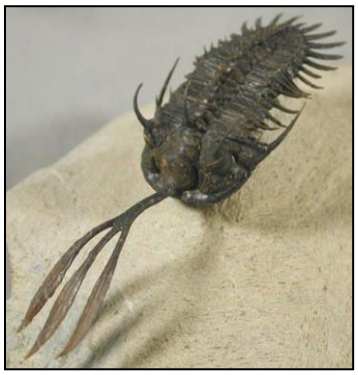

For your exam, you will not need to be able to name each of these trilobites, but will need to be able to **identify key morphological features** and how they provide **evidence** for the trilobites **living environment** and **mode of life**.

2) During which geological period were large arthropods particularly prevalent? Why did they grown so large?

3) What resulted in the end of the "Age of the Arthropods"? What happened to result in them being less successful?

4) What is Pikaia and why is it particularly significant in the evolution of life?

Mass Extinctions

1)

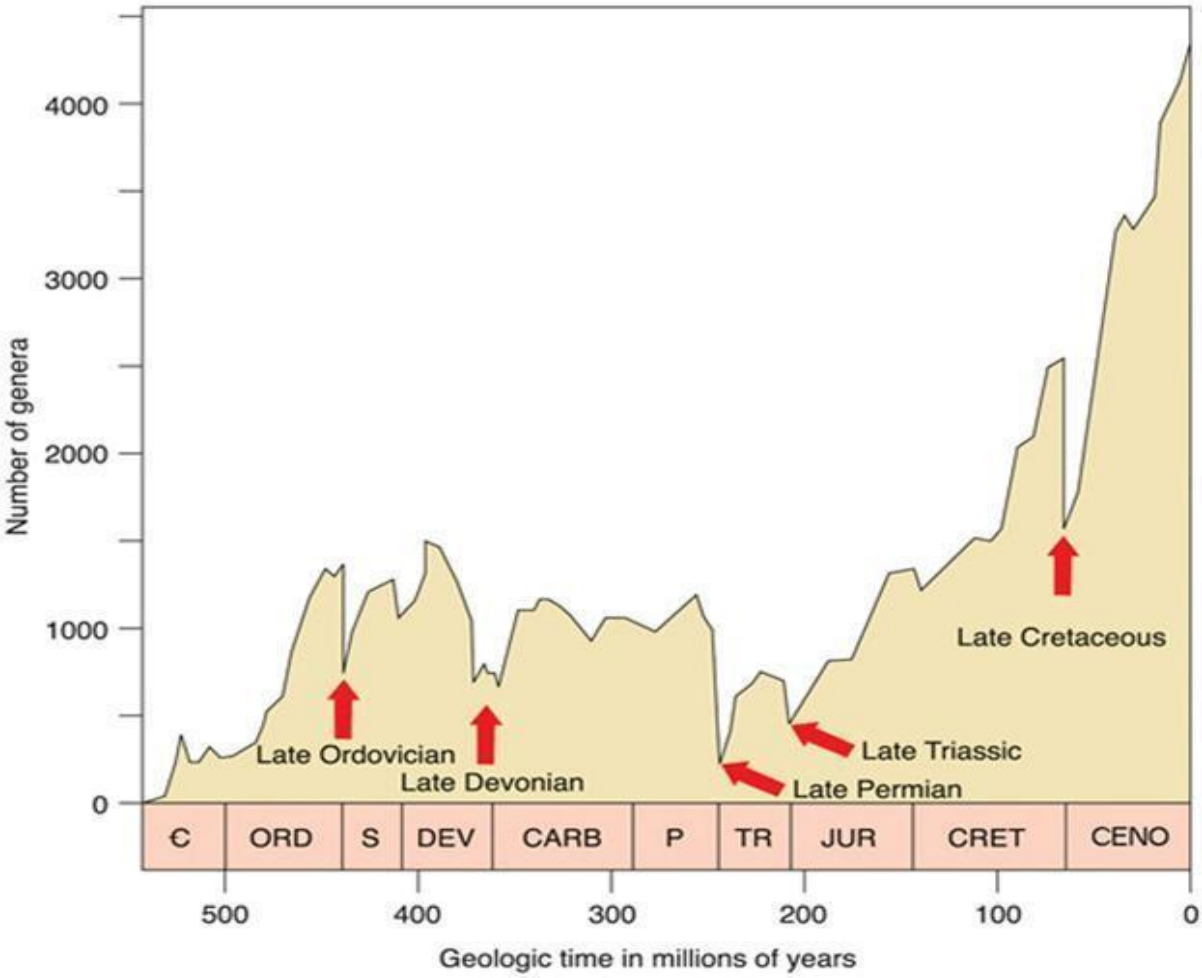

Using the "Mass Extinctions" Textbook Notes on Moodle, create a geological timeline to include the 5 main mass extinction events, and when key species identified in the video were prevalent. You need to include approximately how many species became extinct (as a percentage of total species), and the probable cause of the mass extinction event.

2) Describe how each of the following factors could cause mass extinctions: a) **Supercontinent Formation**

b) **Extra-Terrestrial Impacts**
c) **Flood Basalt Eruptions**
d) **Methane Hydrates and Global Warming**
e) **Rapid and Major Glaciation Events**

3) What is the K-T Mass Extinction? What do Geologists believe is the most probable cause of this Mass Extinction Event and what is the evidence to support this conclusion?

On the following two pages there are a series of morphological features from different fossils – match the feature to the correct fossil group.

Morphological feature	Fossil group
adductor muscle scar	
ambulacrum	
anterior groove	
aperture	
apical system	
appendages	
body chamber	
brachia	
brachial valve	
cephalon	
calice	
calyx	
columella	
commissure	
compound eye	

Morphological feature	Fossil group
ossicle	
pallial line	
pallial sinus	
pedicle	
pedicle foramen	
pedicle valve	
periproct	
peristome	
phragmacone	
plastron	
pleuron/pleura	
pore pair	
pygidium	
rhabdosome	
right valve	

corallite	
diductor muscle scar	
dissepiment	
exoskeleton	
fasciole	
facial suture	
fixed cheek	
free cheek	
gape	
glabella	
guard	
hinge line	
interambulacrum	
keel	
labrum	
left valve	
lobe	
lophophore support	
madreporite	
nema	

saddle	
septum/septa	
septal neck	
sicula	
siphuncle	
spine	
spire	
stem	
stipe	
sulcus	
suture line	
tabula/tabulae	
test	
theca/thecae	
thorax	
tube feet	
tubercle	
umbilicus	
umbo	
umbone	

Complete the two revision sheets on the following page to review your knowledge of fossil groups.

Fossils

Fossil Types	
Body fossil	
Trace fossil	
Principles	
Uniformitarianism	
Fossilisation Processes	
Mineral replacement	
Calcification	
Silicification	
Pyritisation	
Carbonisation	
Mould & cast	
Fossil Assemblages	
Life assemblage	
Death assemblage	
Derived fossil	
Relative Dating	
Zone fossils	

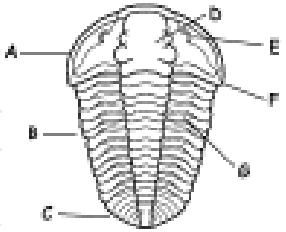

Group	Trilobite
A	
B	
C	
D	
E	
F	

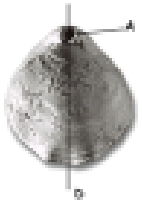

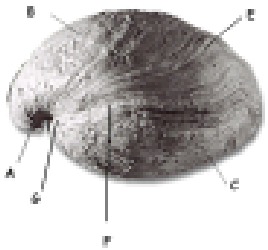

Group	Brachiopod
A	
B	
C	
D	
E	
F	
G	

Group	Bivalve
A	
B	
C	
D	
E	

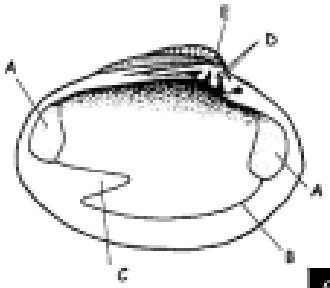

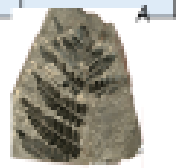

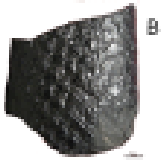

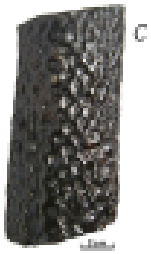

Group	Plant
A	
B	
C	

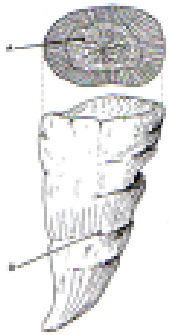

Group	Solitary Coral
A	
B	

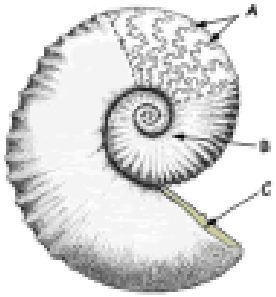

Group	Ammonoid
A	
B	
C	

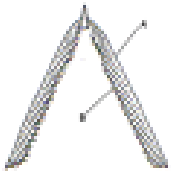

Group	Graptolite
A	
B	

Relative Dating

Relative Dating Principles	
Relative dating	
Principle of Superposition	
Way-up criteria	
Law of Cross-cutting relationship	
Included fragments	
Zone fossils	
Zone Fossil Characteristics	
Ammonoids	
Graptolites	

Ammonoid Evolutionary Changes

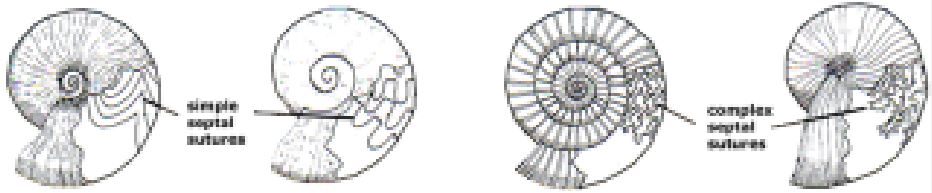

Igneous Rock Way-up Structures

Sedimentary Rock Way-up Structures

Metamorphic Rock Way-up Structures

Fossil Way-up Structures

Graptolite Evolutionary Changes

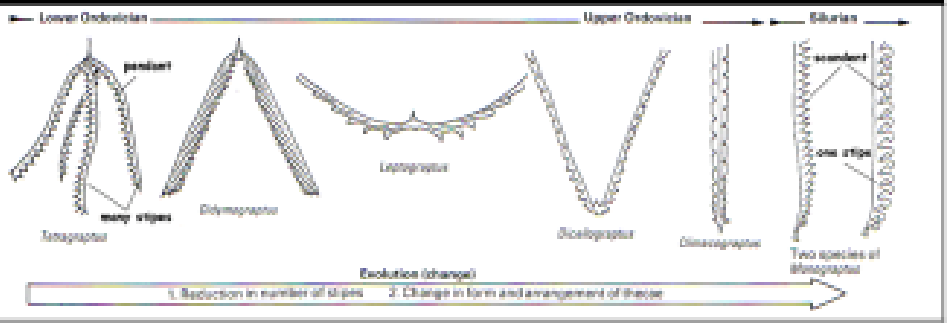